Name ..... Class ..... Date .....

Add two two-digit numbers

1

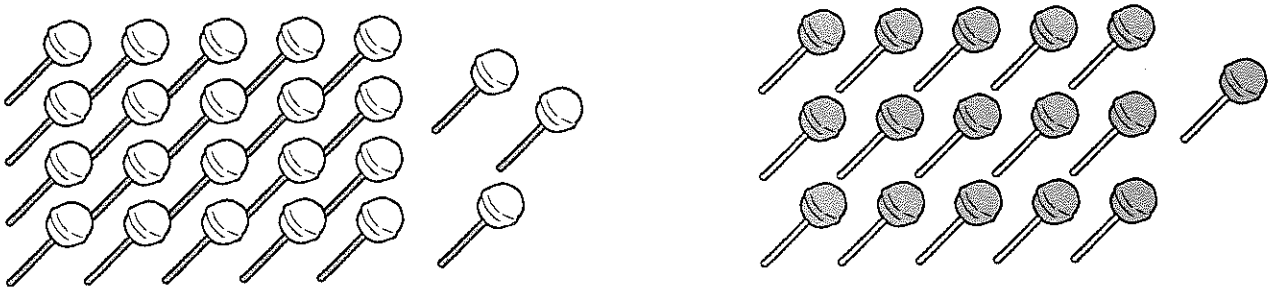

How many lollipops are there altogether? ☐ + ☐ = ☐

2 Add the following.

a 31 + 54 = ☐

b 26 + 43 = ☐

c 64 + 32 = ☐

d 52 + 37 = ☐

e 65 + 23 = ☐

f 72 + 25 = ☐

3

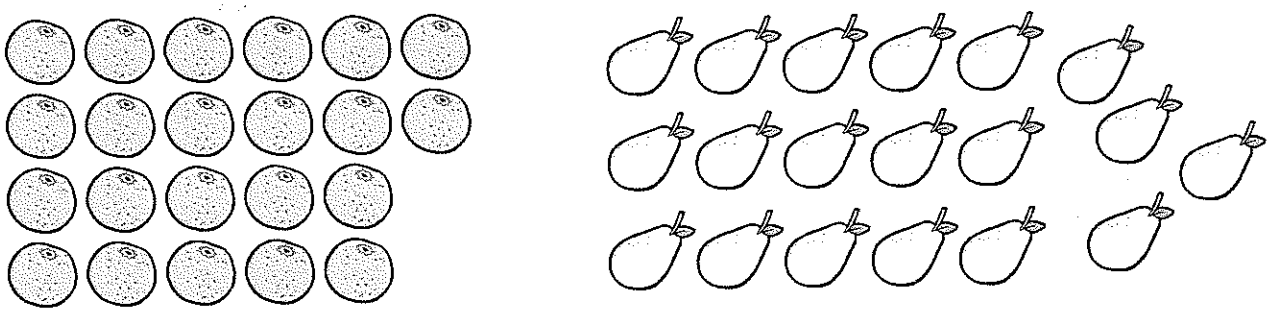

How many oranges and pears are there in total? ☐ + ☐ = ☐

4 These are more difficult. Try them.

a 56 + 24 = ☐

b 72 + 19 = ☐

c 58 + 36 = ☐

d 27 + 57 = ☐

e 49 + 38 = ☐

f 37 + 45 = ☐

© Copyright HeadStart Primary Ltd

Name ..... Class ..... Date .....

Subtract two two-digit numbers

1

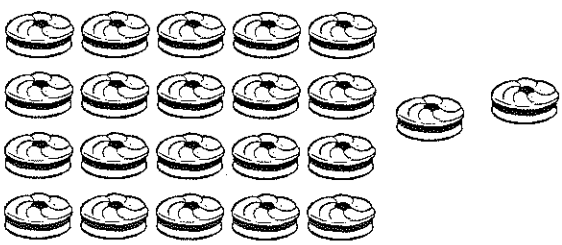

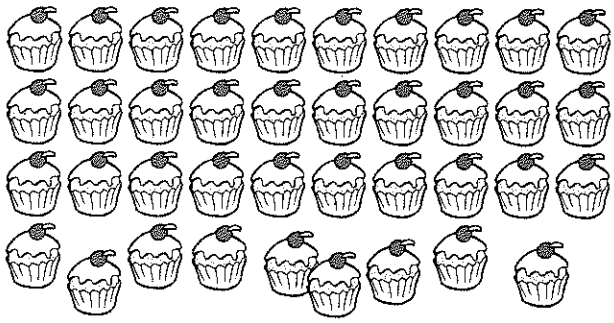

How many more cakes than biscuits can you see? ☐ – ☐ = ☐

2 Solve the following.

a) 78 – 64 = ☐

b) 59 – 35 = ☐

c) 47 – 31 = ☐

d) 63 – 12 = ☐

e) 88 – 33 = ☐

f) 97 – 22 = ☐

3

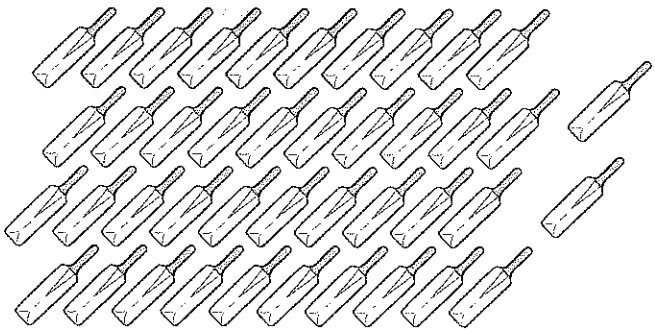

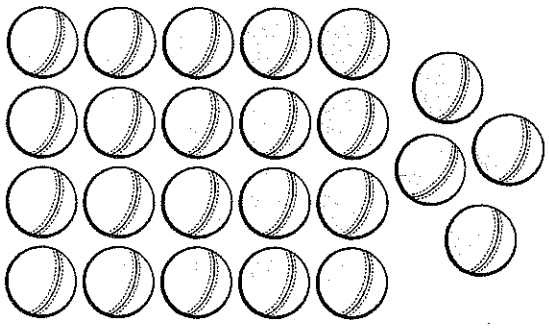

How many more bats than balls are there? ☐ – ☐ = ☐

4 Have a go at these.

a) 64 – 57 = ☐

b) 93 – 86 = ☐

c) 82 – 47 = ☐

d) 76 – 18 = ☐

e) 62 – 27 = ☐

f) 94 – 28 = ☐

© Copyright HeadStart Primary Ltd